



Count the objects in each box,  
and circle the correct number.


Name: \_\_\_\_\_




3      13      23




2      12      22




6      16      26



5      15      25




8      18      28




10      20      30

Count the objects in each box,  
and circle the correct number.


Name: \_\_\_\_\_



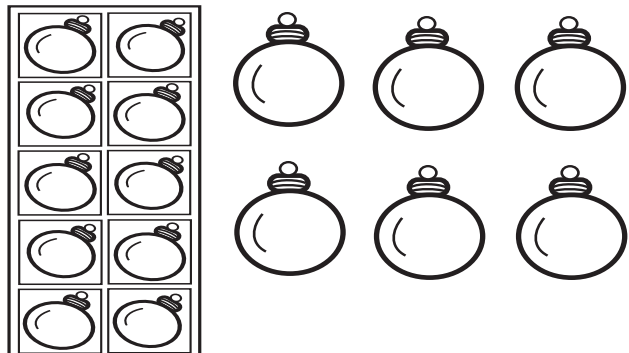
3      13      23



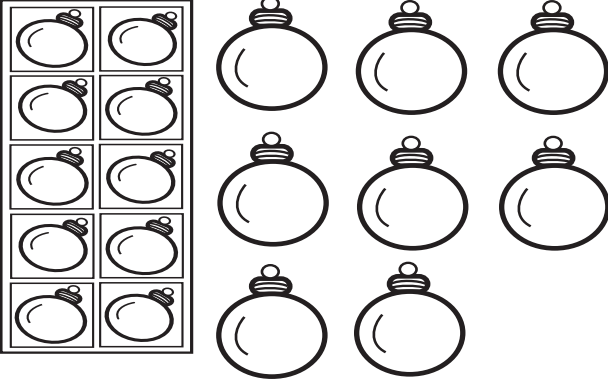
5      15      25




1      11      21



6      16      26




8      18      28




4      14      24

Count the objects in each box,  
and circle the correct number.


Name: \_\_\_\_\_




1      10      20




2      12      12




5      15      15



9      19      29



7      17      27



2      12      20